THE BALMER SPECTRUM OF HYDROGEN

There are two primary relationships that you need to know about light:

$$c = \lambda f \quad \text{and} \quad E_{photon} = hf = h\left(\frac{c}{\lambda}\right)$$

where:

λ = the wavelength of light (in meters).

f = the frequency of light (in Hertz which are cycles/second).

c = speed of light — **$c = 2.998 \times 10^{8}$ meters/second**

h = Planck's constant — **$h = 6.6256 \times 10^{-34}$ Joules·second**

PHOTON ABSORPTION AND EMISSION BY ATOMS:

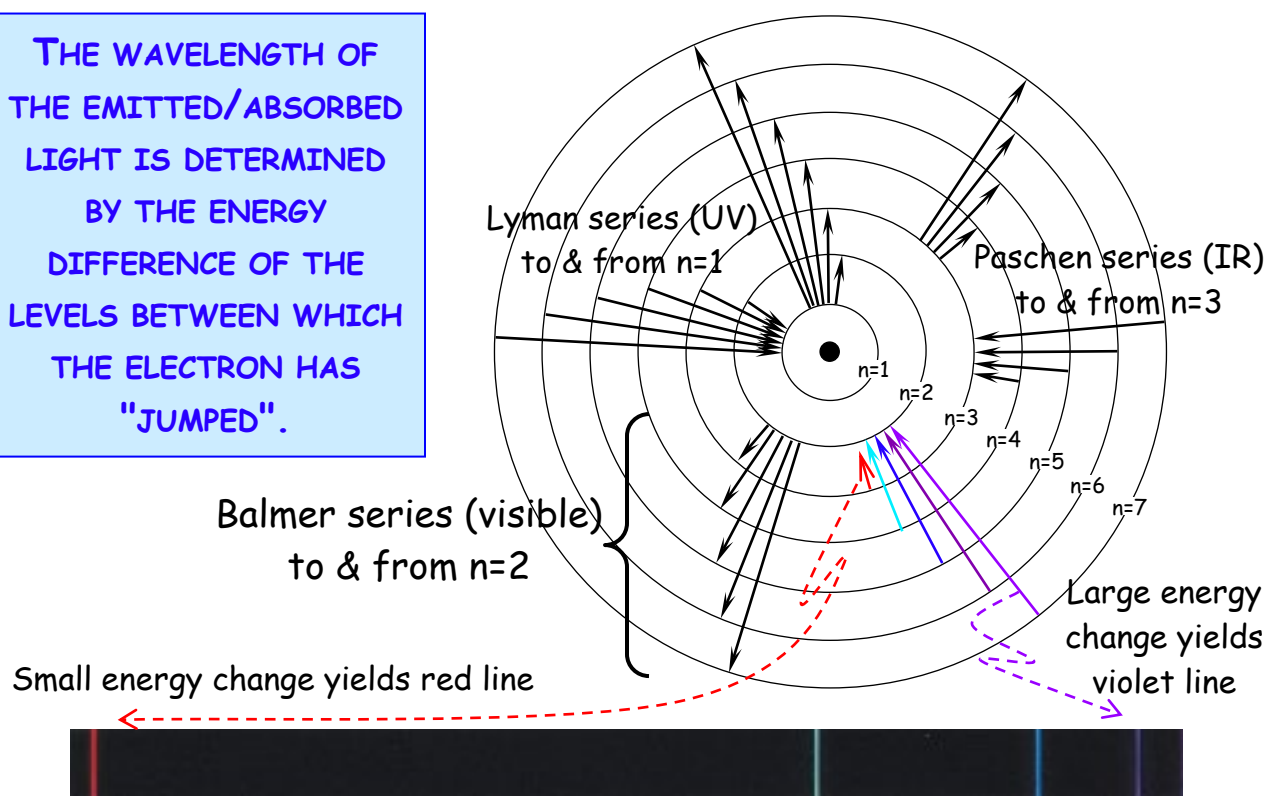

In atoms, the electrons are arranged in energy levels determined by the number of protons in the nucleus. To change energy level, an electron must absorb or emit a photon of an energy exactly equal to the difference in the energy between the two levels. Thus

$$E_{photon} = E_{upper\ Level} - E_{lower\ Level}$$

The energy of the photon shown above then gives

$$\frac{hc}{\lambda} = E_{upper\ Level} - E_{lower\ Level} \quad \text{or} \quad \lambda = \frac{hc}{E_{upper\ Level} - E_{lower\ Level}}$$

THE WAVELENGTH OF THE EMITTED/ABSORBED LIGHT IS DETERMINED BY THE ENERGY DIFFERENCE OF THE LEVELS BETWEEN WHICH THE ELECTRON HAS "JUMPED".

The Experiment: Measuring Wavelength, Calculating Energy

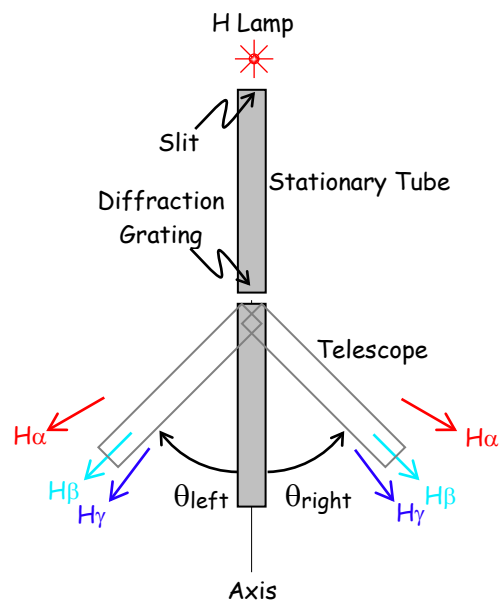

Use a spectroscope to observe and note the positions of the Balmer lines of hydrogen. Measure the angles to within 0.5° on the left and right sides of the axis and average the values. Then take the sin of each average angle.

a)[18] Find each of the three Balmer lines *on both sides of the stationary tube* by swinging the telescope left and right. Center the crosshair on each line and record the angles, average and sine of the average.

Line	Color	Angle (θ) left	right	average	$\sin(\theta_{average})$
H_α	Red				
H_β	Teal				
H_γ	Violet				

b) The relationship for the Hα (red) line and *any* other line is:

$$\frac{\lambda_{\text{any line}}}{\sin\theta_{\text{any line}}} = \frac{\lambda_{\text{red line}}}{\sin\theta_{\text{red line}}} \xrightarrow[\text{magic of algebra...}]{\text{through the}} \lambda_{\text{any line}} = \left(\frac{\lambda_{\text{red line}}}{\sin\theta_{\text{red line}}}\right)\sin\theta_{\text{any line}}$$

where λ_{red} = 656.3 nm.

c)[10] Use your measurements of sin<θ> and the wavelength of the red line to complete the following table. Be sure to use the "Wavelength (meters)" values to calculate the "Photon Energy"! (1 nanometer = 10^{-9} meter)

Line	Color	Transition Levels	Wavelength (λ)	Wavelength (λ)	Photon Energy (E=hc/λ)
H_α	Red	n=3 to n=2	656.3 nm	656.3 x 10^{-9} m	3.027 x 10^{-19} Joules
H_β	Teal	n=4 to n=2		_____ x 10^{-9} m	_____ x 10^{-19} Joules
H_γ	Violet	n=5 to n=2		_____ x 10^{-9} m	_____ x 10^{-19} Joules

d)[2] Compare these values the standard values below and discuss the accuracy of your measurements. How could your measurements be improved?

Line	Color	λ (nm)	E (10^{-19} J)
H_α	Red	656.3	3.03
H_β	Teal	486.1	4.09
H_γ	Violet	434.0	4.58